DIVIDE BY 2 GRADE 1 EXERCISES WORKSHEET

Divide the numbers and write the solutions.

2 ⟌ 28	2 ⟌ 16	2 ⟌ 32	2 ⟌ 44
2 ⟌ 18	2 ⟌ 24	2 ⟌ 36	2 ⟌ 42
2 ⟌ 14	2 ⟌ 22	2 ⟌ 38	2 ⟌ 46
2 ⟌ 48	2 ⟌ 34	2 ⟌ 12	2 ⟌ 26
2 ⟌ 58	2 ⟌ 62	2 ⟌ 76	2 ⟌ 84

Copyright © 2013. englishwsheets.com. All rights reserved.