ADDITION (1 TO 5) GRADE 1 MATHS WORKSHEET

Look at the pictures and the numbers and solve the problems

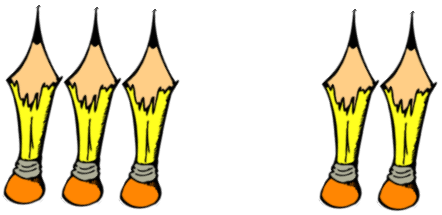

3 + 2 = ____

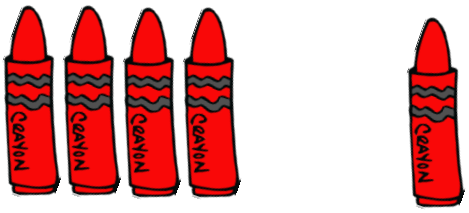

4 + 1 = ____

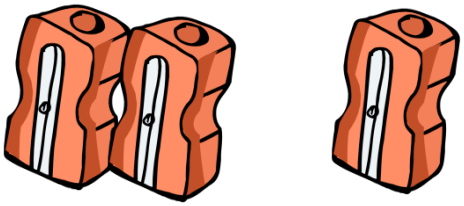

2 + 1 = ____

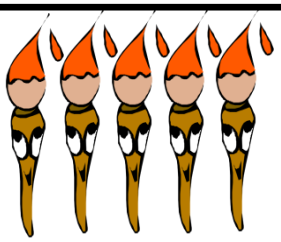

5 + 0 = ____

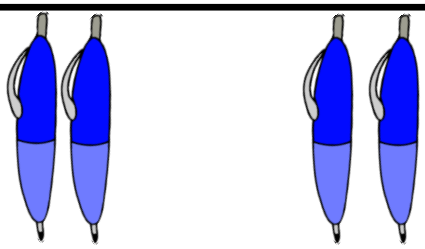

2 + 2 = ____

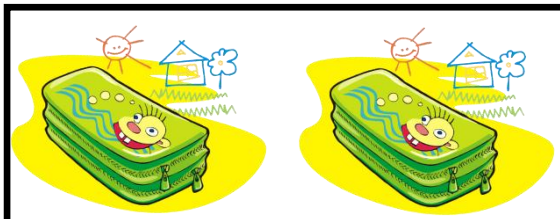

1 + 1 = ____

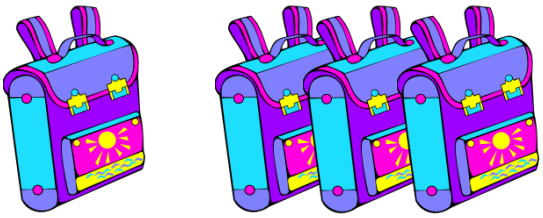

1 + 3 = ____

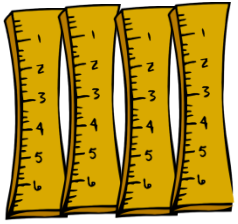

0 + 4 = ____

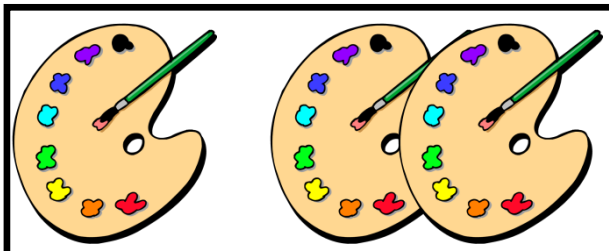

1 + 2 = ____

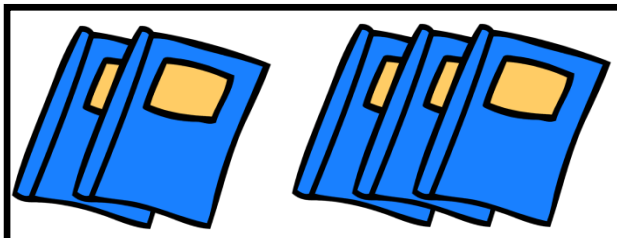

2 + 3 = ____

Copyright © 2013. englishwsheets.com. All rights reserved.