ADDITION GRADE 1 WORKSHEET (SINGLE DIGIT)

Count the fruit , write the numbers in correct places and add them.

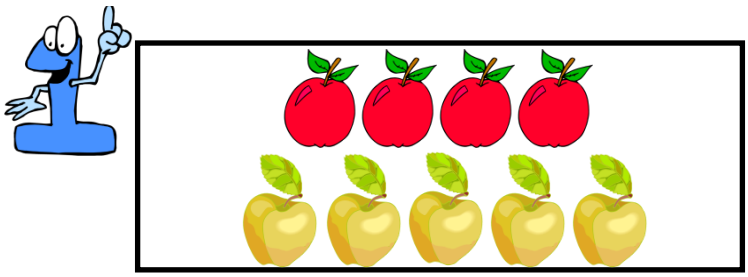

.... + ... = ...

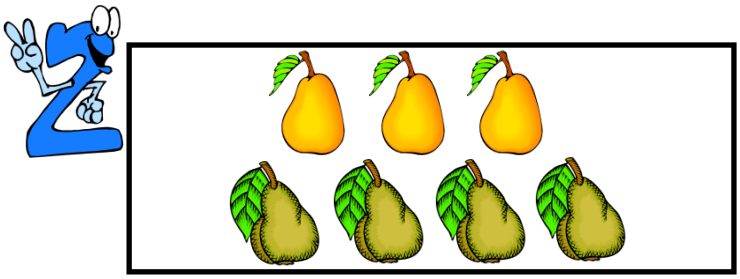

.... + ... = ...

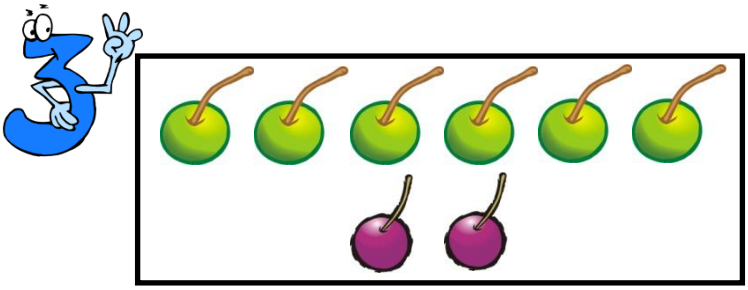

.... + ... = ...

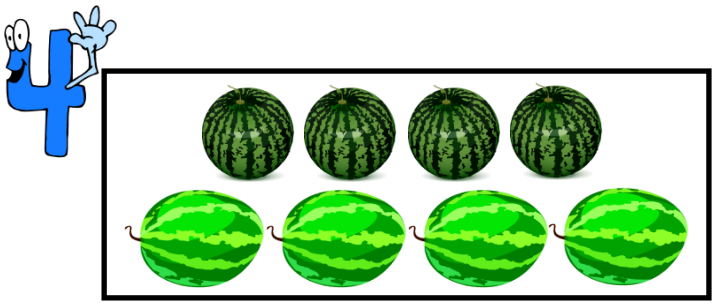

.... + ... = ...

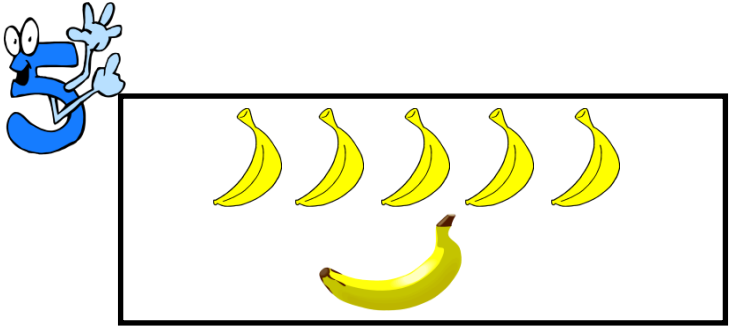

.... + ... = ...

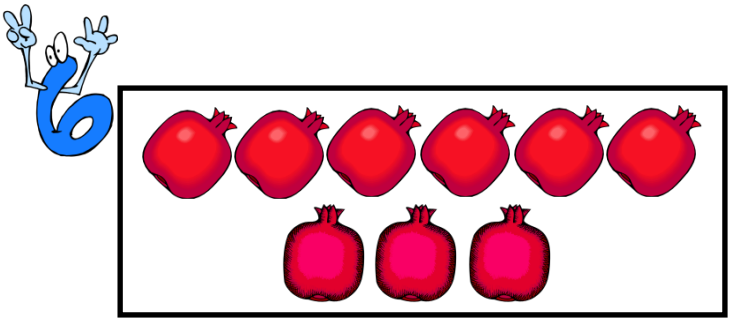

.... + ... = ...

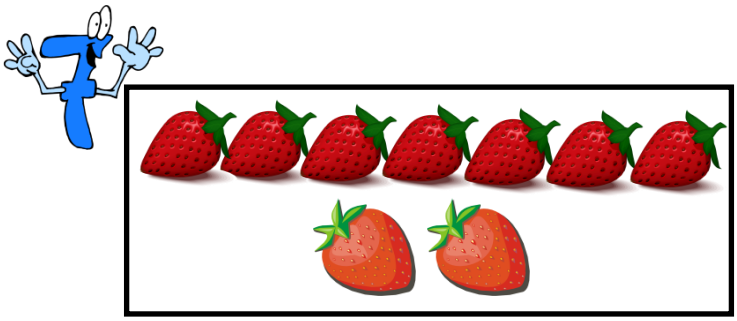

.... + ... = ...

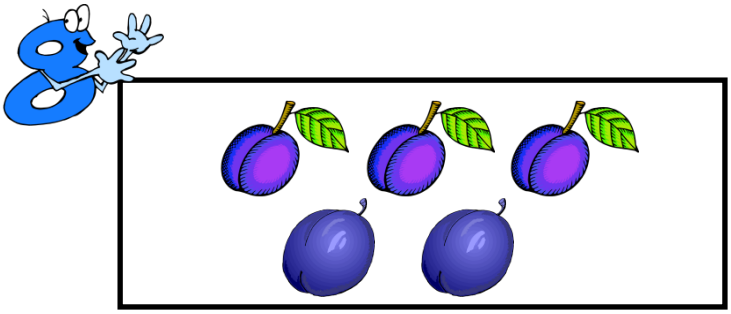

.... + ... = ...

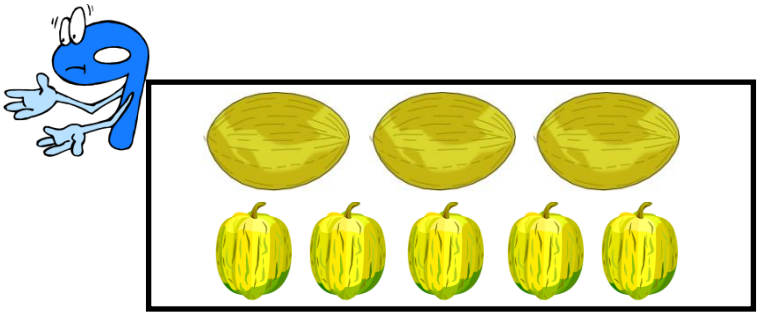

.... + ... = ...

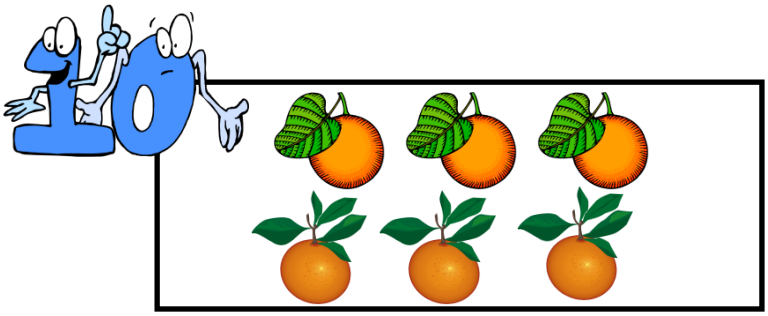

.... + ... = ...

Copyright © 2013. englishwsheets.com. All rights reserved.

ADDITION GRADE 1 WORKSHEET (SINGLE DIGIT) ANSWER KEY

Count the fruit , write the numbers in correct places and add them.

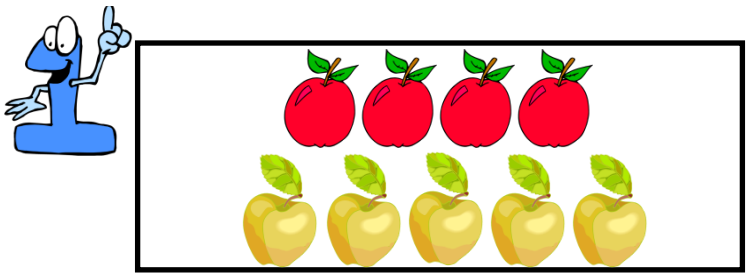

4 + 5 = 9

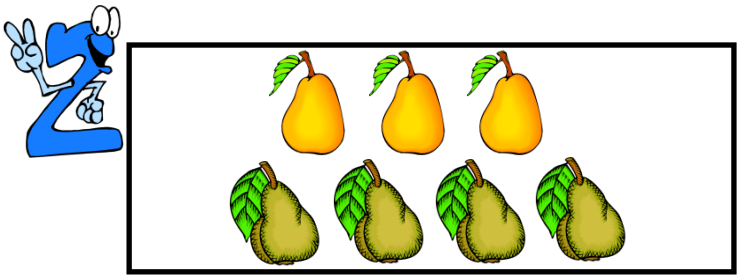

3 + 4 = 7

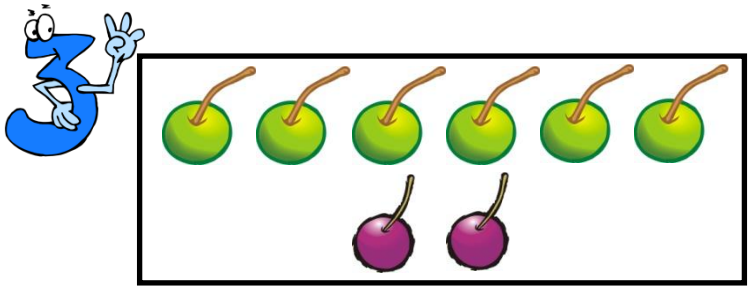

6 + 2 = 8

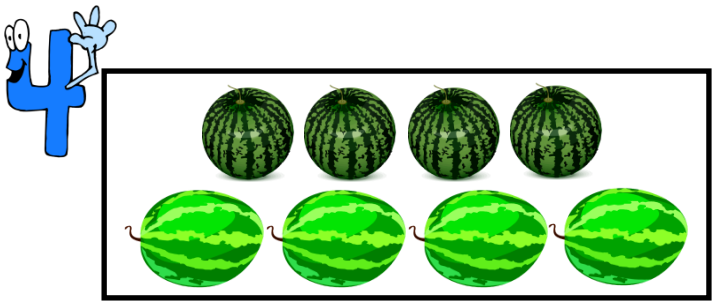

4 + 4 = 8

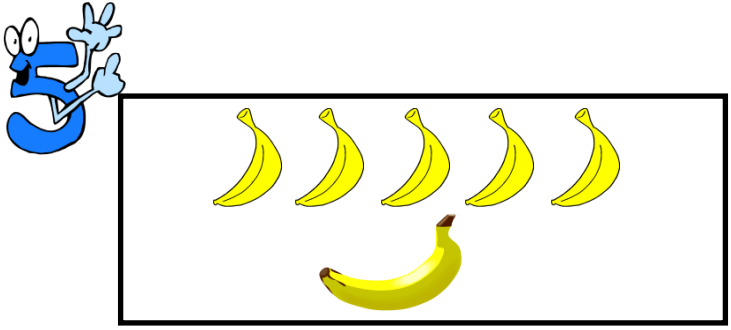

5 + 1 = 6

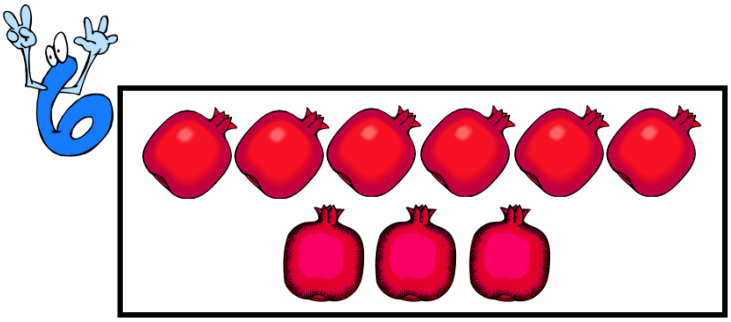

6 + 3 = 9

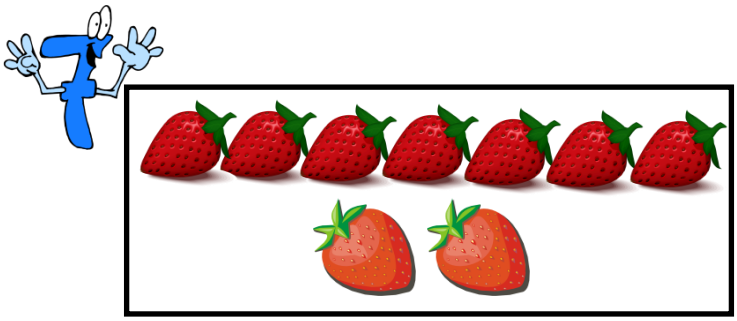

7 + 2 = 9

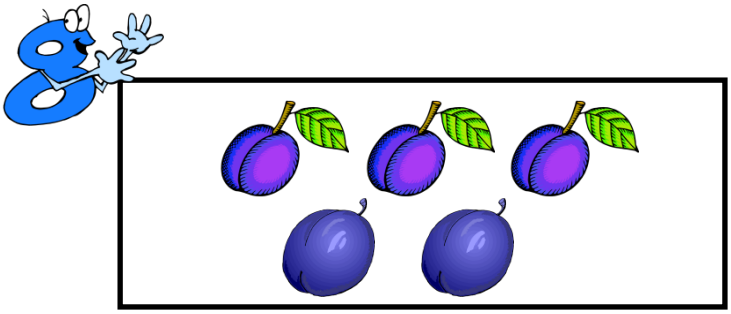

3 + 2 = 5

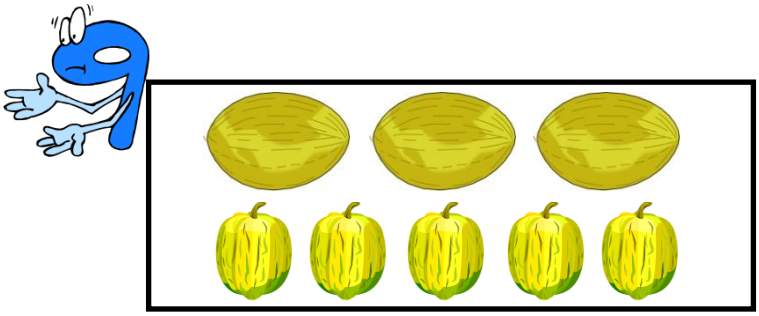

3 + 5 = 8

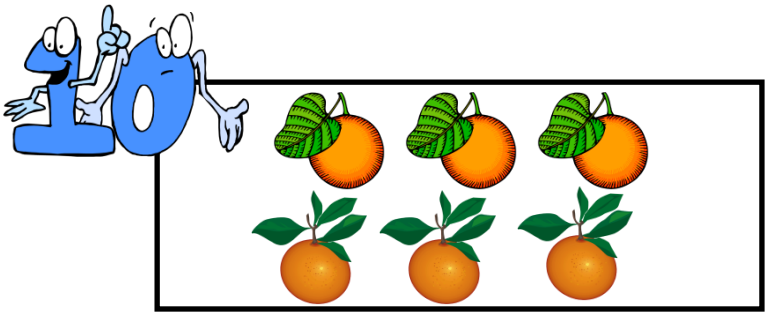

3 + 3 = 6

Copyright © 2013. englishwsheets.com. All rights reserved.